Year 3 Securing Maths Skills Sheet 10

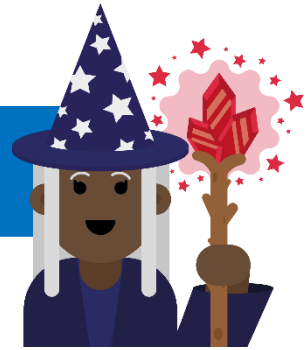

Task	Monday	Tuesday	Wednesday	Thursday	Friday
Write the number 10 more and 100 more.	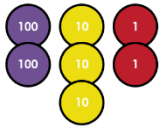	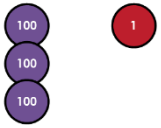	460	736	591
Complete the calculations.	500 + 100 =	300 + 400 =	800 - 400 =	700 + 200 =	600 - 400 =
Complete the calculations.	7 x 2 =	22 ÷ 2 =	0 x 2 =	2 ÷ 2 =	18 ÷ 2 =

Circle one third.	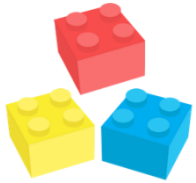	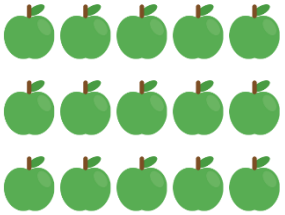	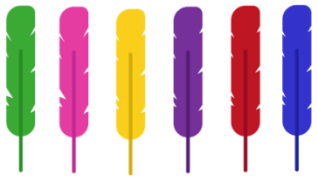	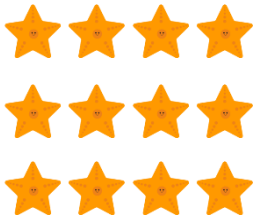	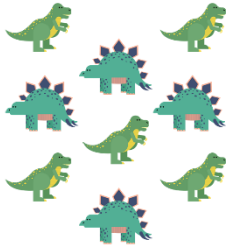
Circle the smallest amount.	A. 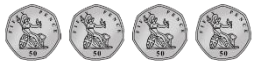 B. 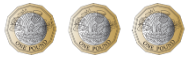	A. 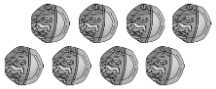 B. 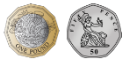	A. 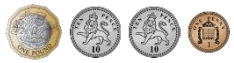 B. 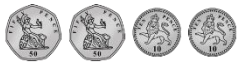	A. 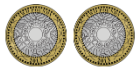 B. 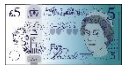	A. 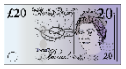 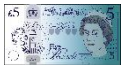 B. 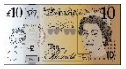 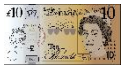
Tick the odd one out.	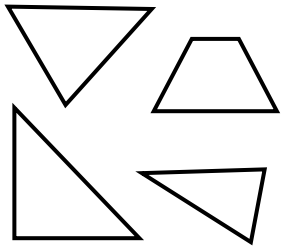	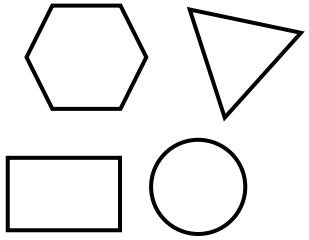	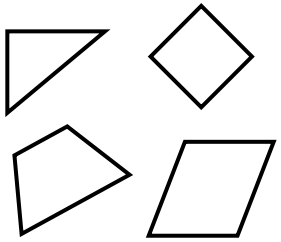	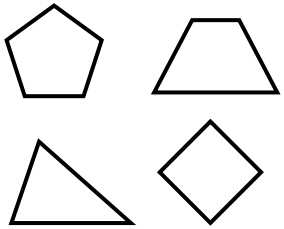	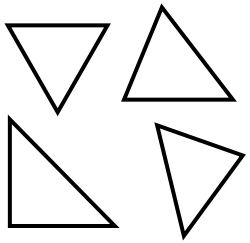

© Copyright Deepening Understanding LTD 2020

Photocopiable for educational purposes only