Date: Monday 1st March 2021

Learning Objective:

- To practise measuring length.

Practise:

1.

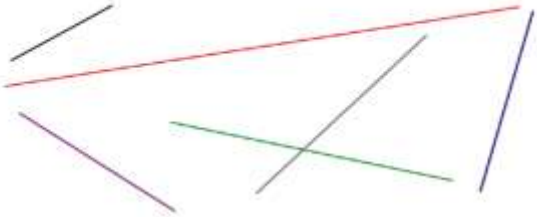

Measure the lines to the nearest centimetre.
Can you measure the lines in millimetres?

2.

What unit of measurement would you use to measure these real life objects? Millimetres, centimetres or metres?

Fingernail	Eraser	Pencil
Height of a house	Length of a playground	Length of a table

3.

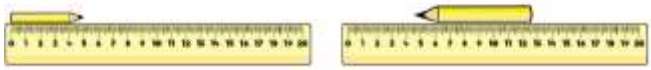

What is the length of each pencil?

Reason:

4.

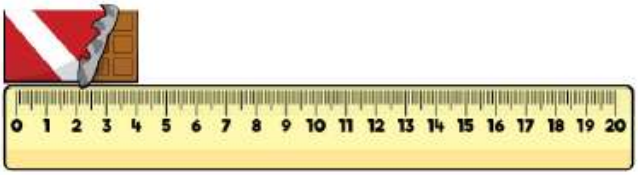

Tommy thinks that this chocolate bar is 4 cm long.
Is he correct?

Convince me.

5.

Three children measured the same toy car.

Eva says that the car is 6 cm and 5 mm

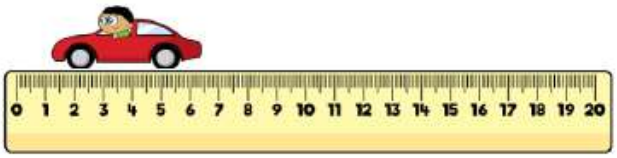

Dexter says the car is 5 cm

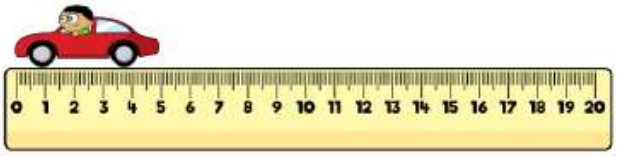

Annie says the car is 4 cm 5 mm

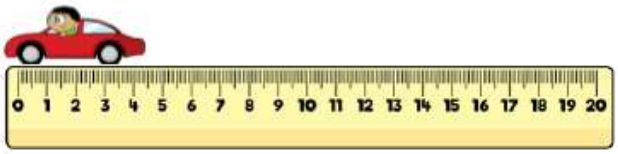

Who is correct?
Who is incorrect?
Explain why.

Problem Solve:

6.

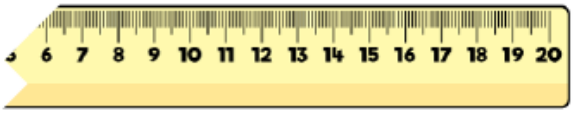

Whitney's ruler is broken.
How could she use it to still measure items?