LO: Counting 1cm squares.

Practice

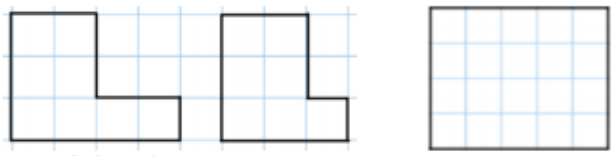

Complete the sentences for each shape.

The area of the shape is ____ squares.

Here is a patchwork quilt.
It is made from different coloured squares.

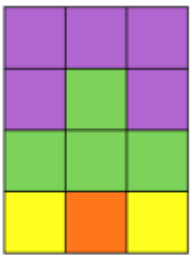

Find the area of each colour.

Purple = ___ squares Green = ___ squares
Yellow = ___ squares Orange = ___ squares

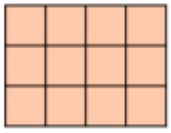

Jack uses his times-tables to count the squares more efficiently.

There are 4 squares in 1 row.
There are 3 rows altogether.
3 rows of 4 squares = 12 squares

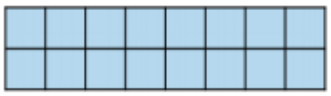

Use Jack's method to find the area of this rectangle.

Reasoning

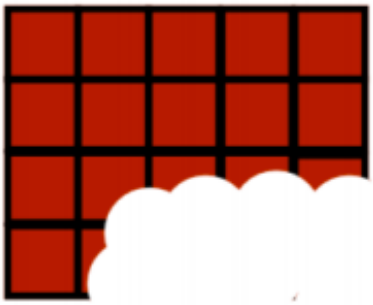

Dexter has taken a bite of the chocolate bar.

The chocolate bar was a rectangle.
Can you work out how many squares of chocolate there were to start with?

Problem Solving

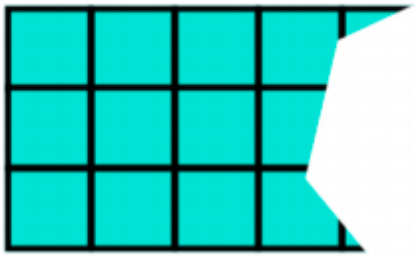

This rectangle has been ripped.

What is the smallest possible area of the original rectangle?

What is the largest possible area if the length of the rectangle is less than 10 squares?