LO: Divide 2 Digit by 1 Digit

Practice

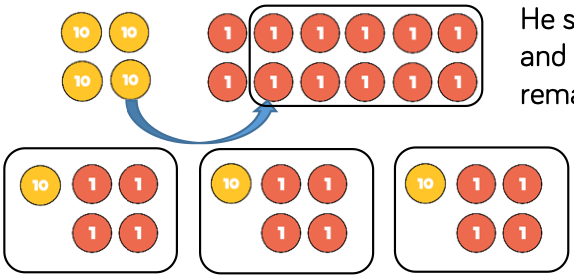

Ron uses place value counters to divide 42 into three equal groups.

He shares the tens first and exchanges the remaining ten for ones.

Then he shares the ones.
42 ÷ 3 = 14

Use Ron's method to calculate 48 ÷ 3 , 52 ÷ 4 and 92 ÷ 8

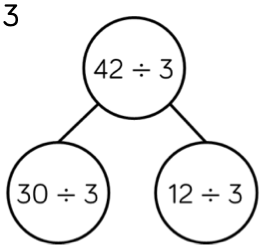

Annie uses a similar method to divide 42 by 3

Tens	Ones
10	1 1 1 1
10	1 1 1 1
10	1 1 1 1

Use Annie's method to calculate:

96 ÷ 8 96 ÷ 4 96 ÷ 3 96 ÷ 6

Reasoning

Compare the statements using <, > or =

48 ÷ 4 ◯ 36 ÷ 3

52 ÷ 4 ◯ 42 ÷ 3

60 ÷ 3 ◯ 60 ÷ 4

Problem Solving.

Amir partitioned a number to help him divide by 8

Some of his working out has been covered with paint.

What number could Amir have started with?

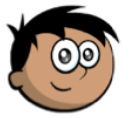

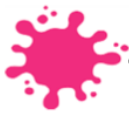

÷ 8

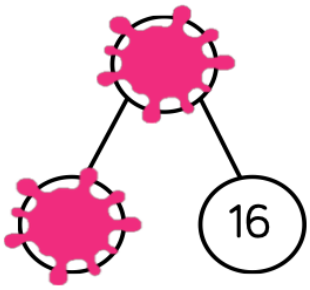